# Electronic Circuits Laboratory
# EE462G
# Lab #8

**BJT Common Emitter Amplifier**

# npn Bipolar Junction Transistor

## BJT in a common-emitter configuration

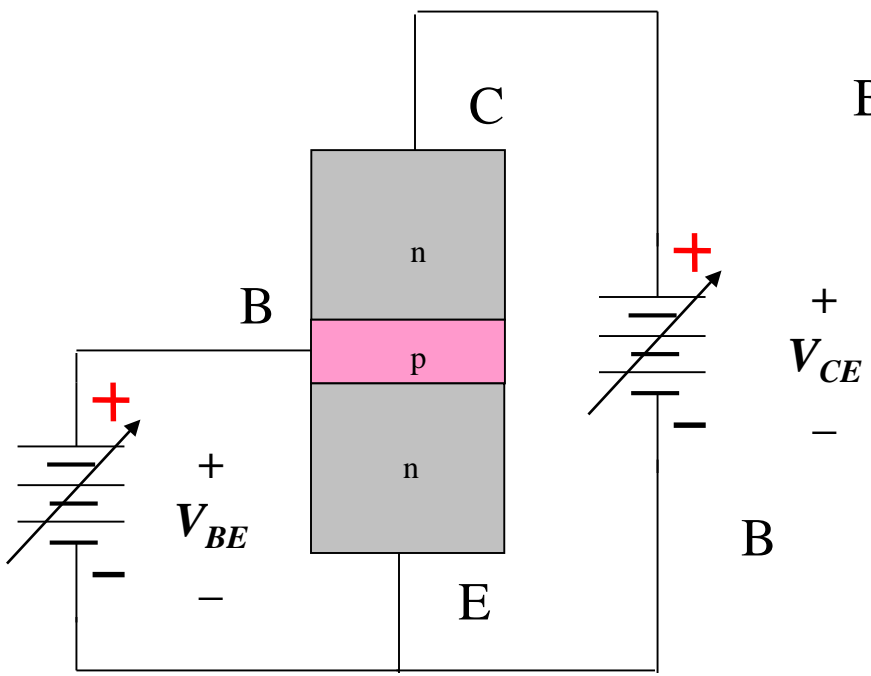


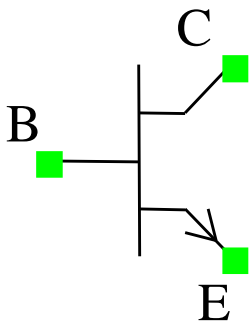


B – Base

C – Collector

E – Emitter

For most applications the BJT is operated in the active region where:

$$V_{BE} \cong 0.6\text{V} \quad \text{and} \quad V_{CE} > V_{BE}$$

# npn BJT Operation

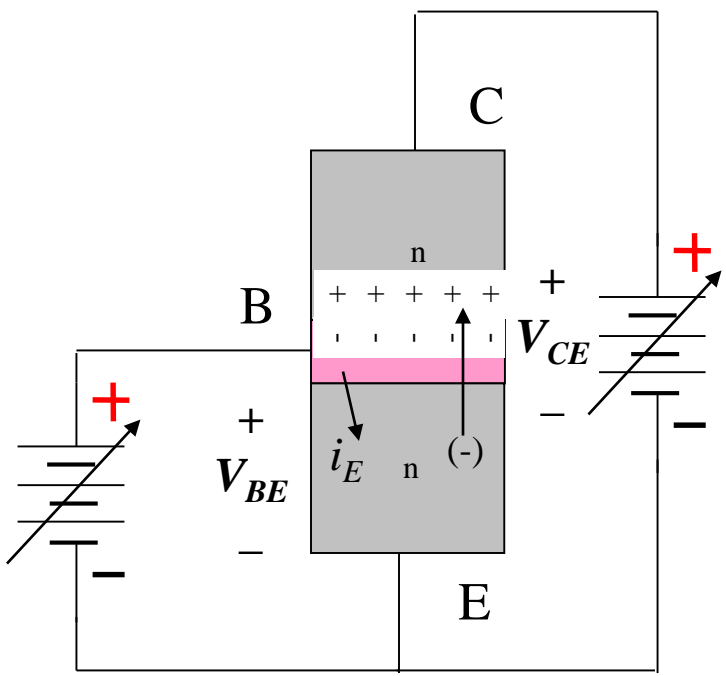

**BJT in a common-emitter configuration in active region ($V_{CE} > V_{BE} \sim .6$V):**

The *pn* junction for $V_{BE}$ is forward biased and current $i_{BE}$ flows according to the Shockley equation:

$$i_E = I_{ES}\left[\mathbf{exp}\left(\frac{V_{BE}}{V_T}\right) - 1\right]$$

where $V_T \cong .26$ mV and $I_{ES}$ ranges from $10^{-12}$ to $10^{-17}$.

Electrons from the emitter flow into the base and are pulled into the depletion region of the reversed biased collector-base junction.

# npn BJT Characteristics

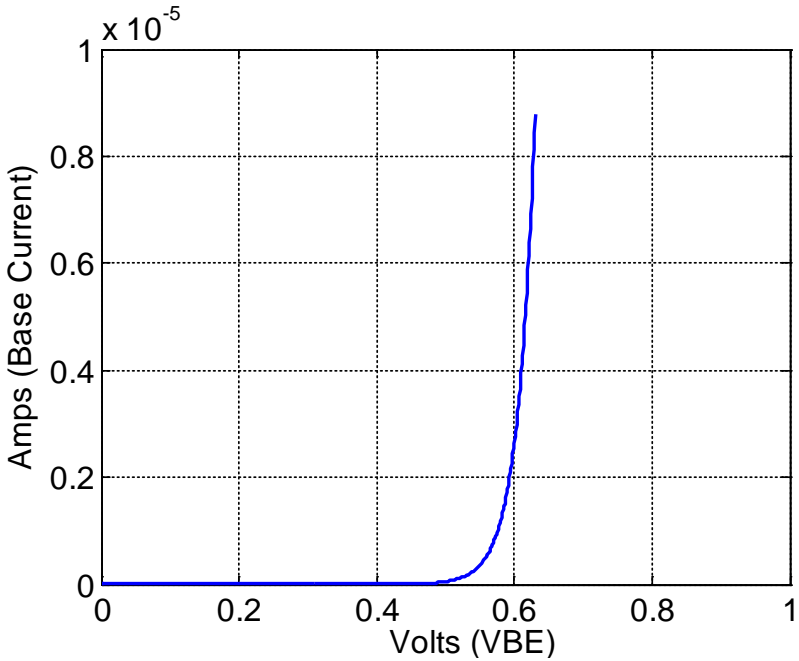

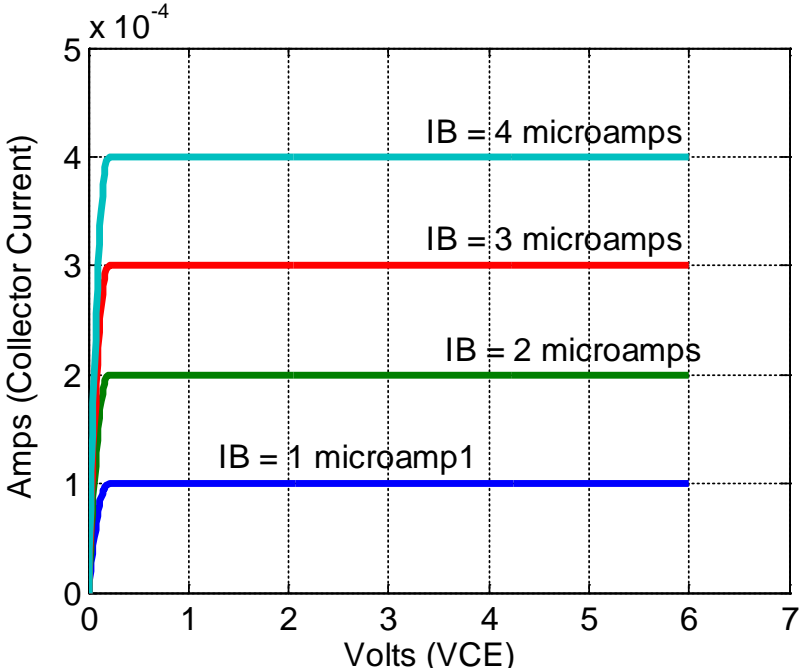

**BJT Transfer Characteristics in active region with $\beta = I_C / I_B = 100$:**

# DC (Biasing) Model

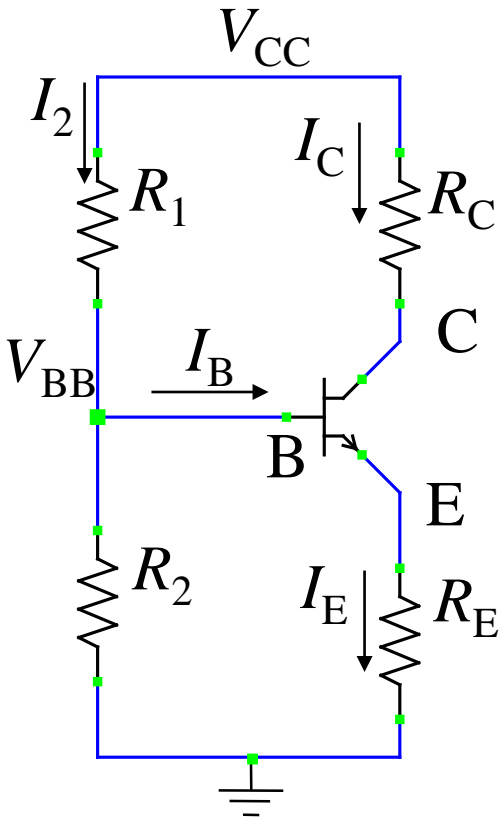

**Equations for the DC operating point, assume $I_B$ <<<< $I_2$:**

$$V_{BB} = V_{CC}\frac{R_2}{R_1 + R_2}$$

$$V_{CC} = I_C R_C + V_{CE} + I_E R_E$$

$$I_C = \beta I_B \qquad I_C + I_B = I_E$$

**Key Result (Load-line Equation):**

$$I_C = \frac{V_{CC}}{R_C + \frac{\beta+1}{\beta}R_E} - \frac{V_{CE}}{R_C + \frac{\beta+1}{\beta}R_E}$$

**How sensitive is $I_c$ to changes in $\beta$?**

# DC (Biasing) Equivalent Model

**Apply Thévenin model to base terminal:**

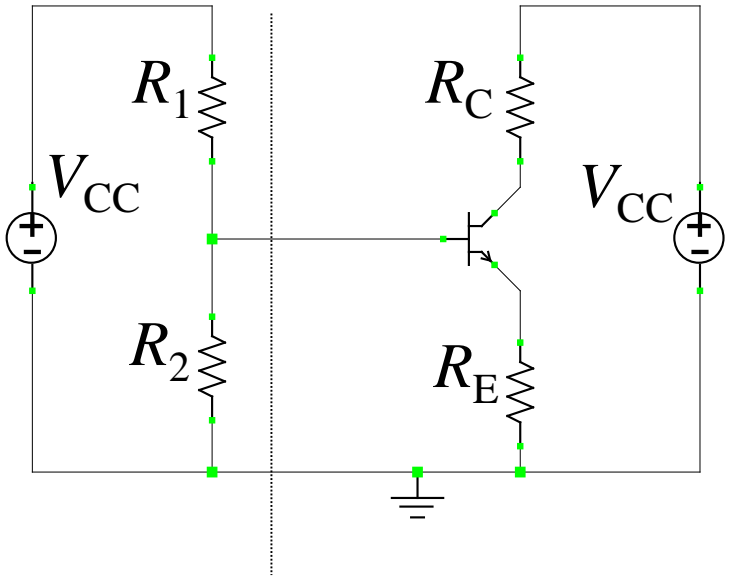


$$V_B = V_{CC}\frac{R_2}{R_1 + R_2} \qquad R_B = \frac{R_2 R_1}{R_1 + R_2}$$

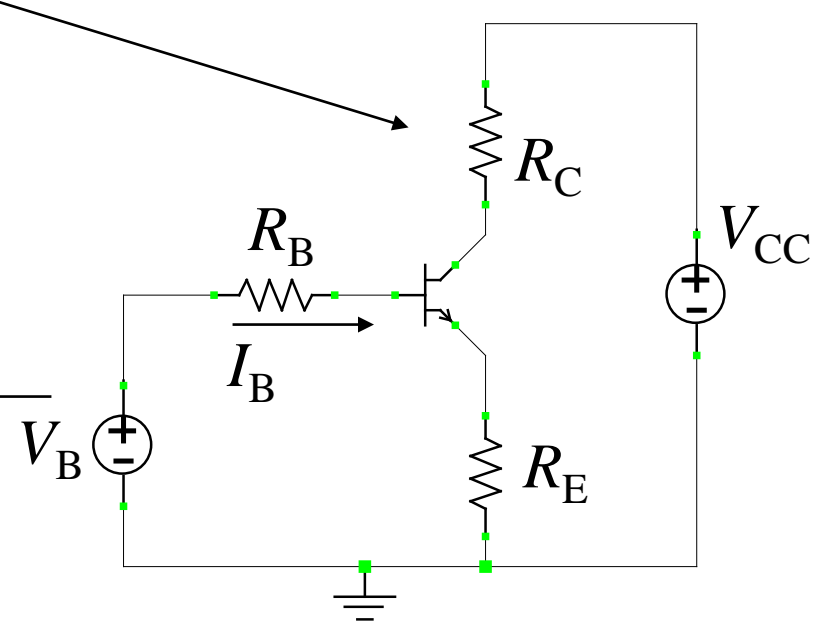


**Load-Line Equation**

$$I_B = \frac{V_B}{R_B + (1+\beta)R_E} - \frac{V_{BE}}{R_B + (1+\beta)R_E}$$

# Load Line Analysis: How to determine the DC current gain β?

If β changes, $I_C$ does not change

$$\frac{V_B}{R_B + (1+\beta)R_E}$$

$$\frac{V_{CC}}{R_C + \frac{\beta}{\beta+1}R_E}$$

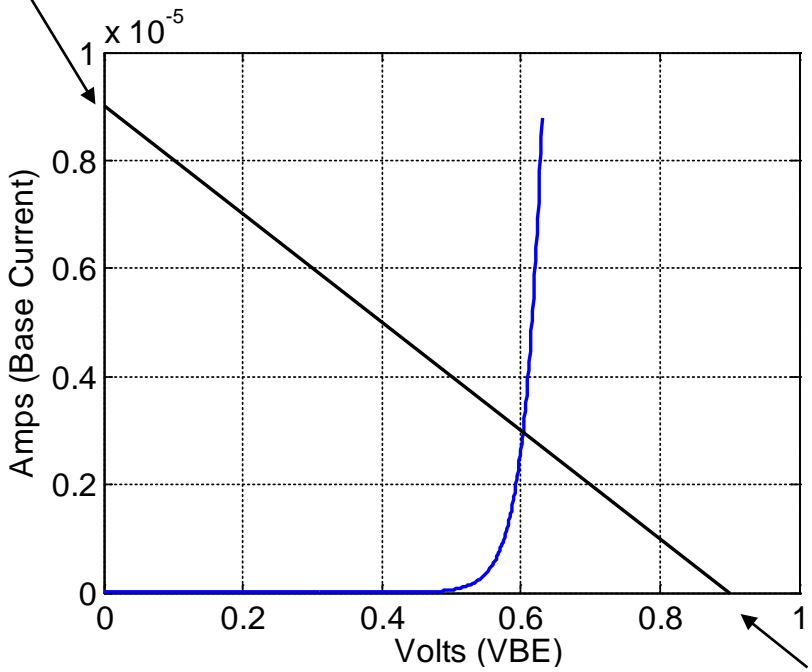


$V_B$

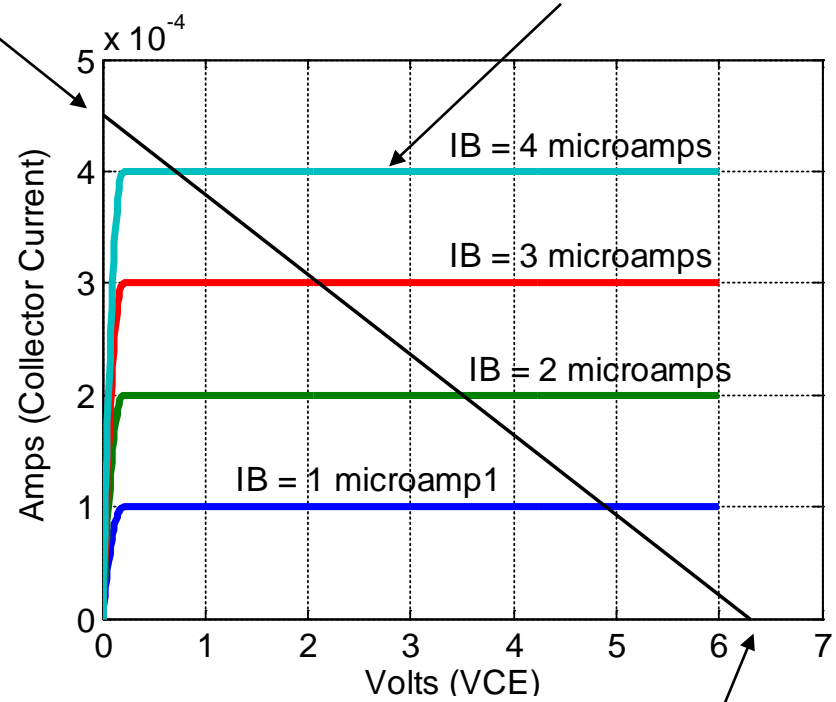


$V_{CC}$

**Qualitatively describe what happens in both curves when β increases(or decreases).**

# Large-Signal (DC) Model

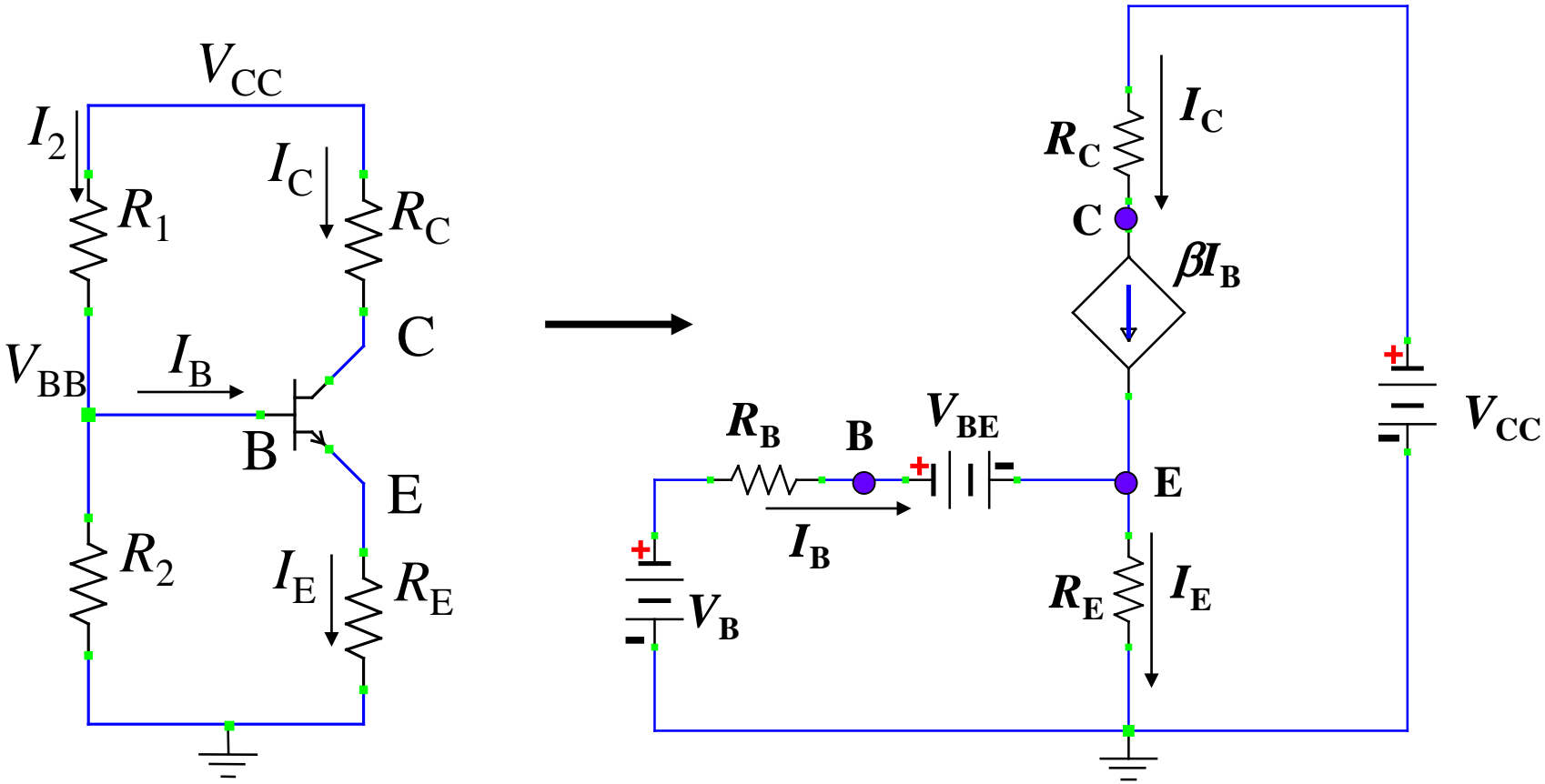

# BJT Amplifier

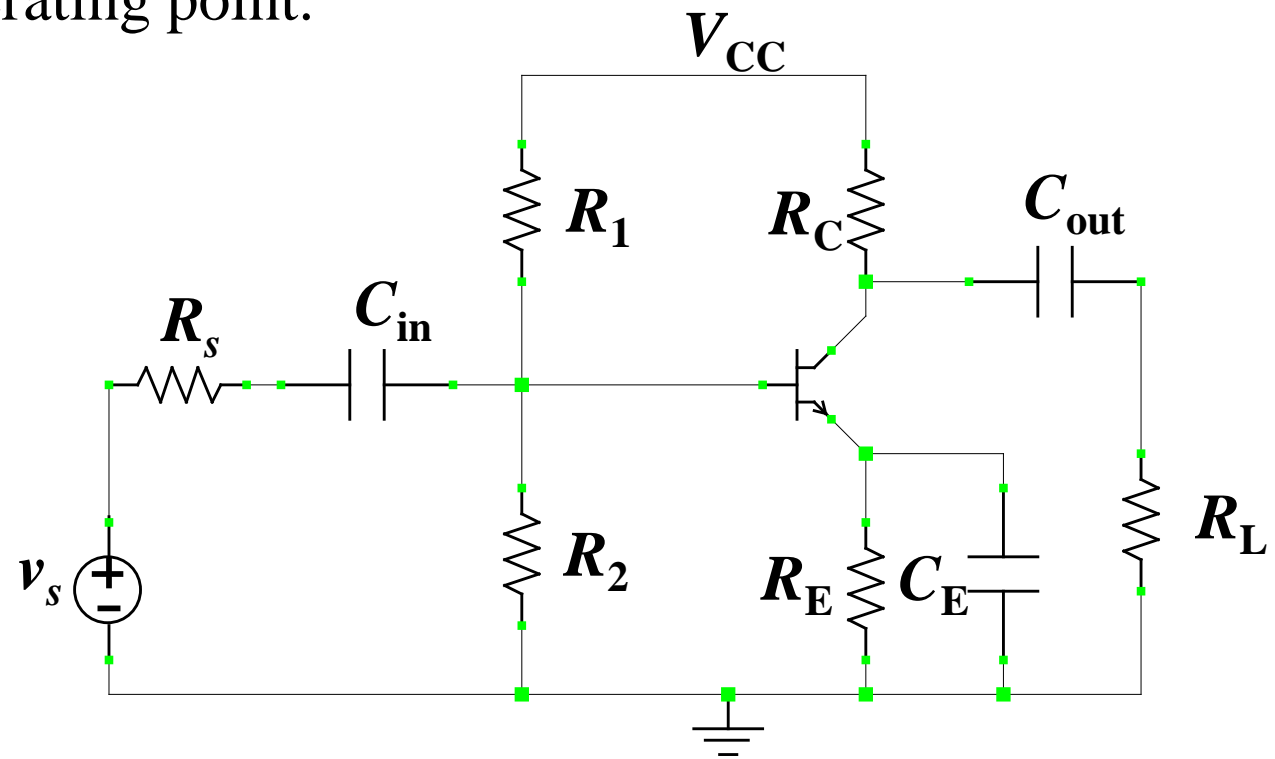

Once the DC operating point is set, the AC input and output are coupled to the amplifier with capacitors so as not to perturb the operating point.

# BJT Amp Small-Signal Model

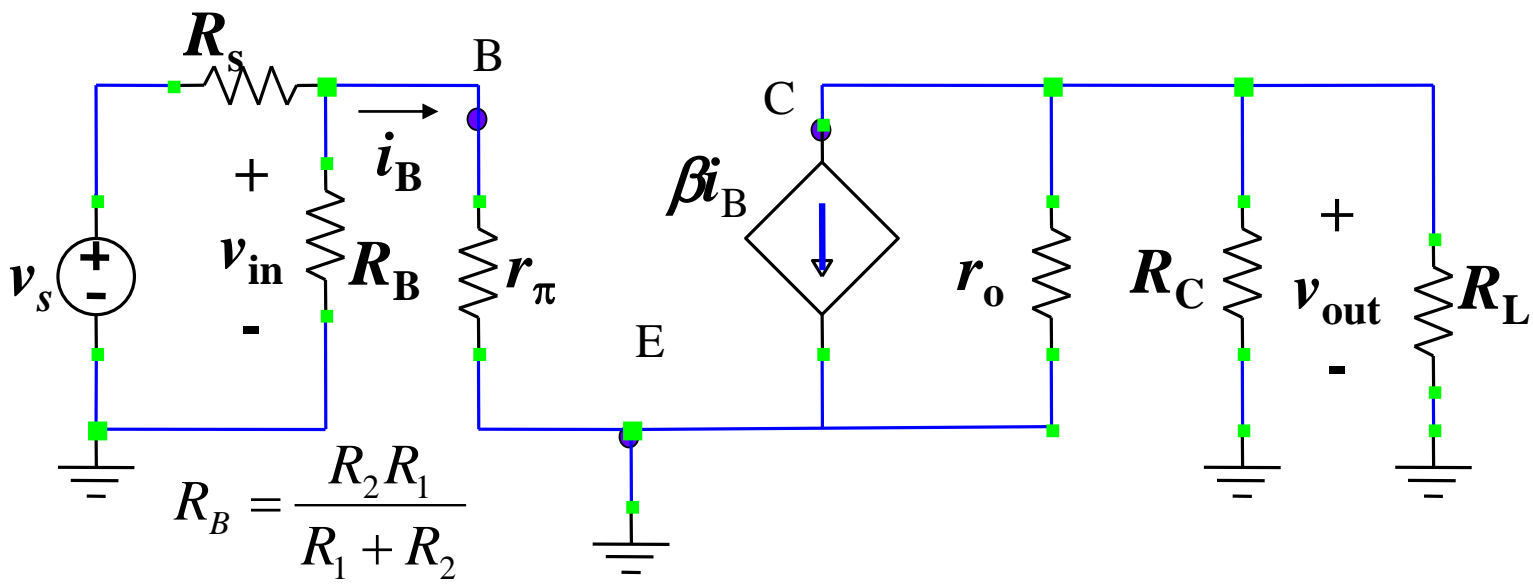

Consider the capacitors as short circuits for the small signal AC and open circuit for DC to obtain the model below. The resistor $r_o$ accounts for the small slope of the I-V characteristics in the forward-active region (often assumed to be infinite). The resistance $r_\pi$ is found from linearizing the nonlinear base-emitter characteristic, which is an exponential diode curve.

$$R_B = \frac{R_2 R_1}{R_1 + R_2}$$

# BJT Amp Small-Signal Model

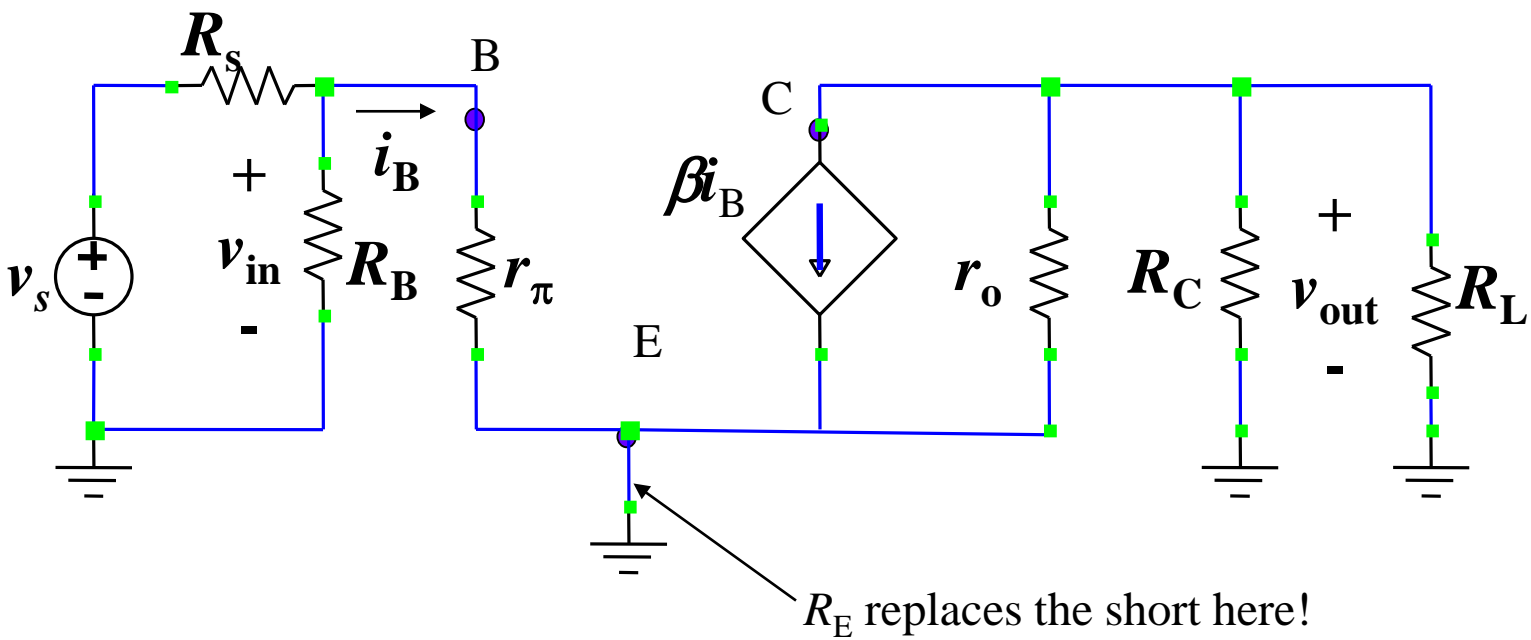

Determine the voltage gain. How would the emitter resistor affect the gain if it was not bypassed?

# Taylor Series

Recall that a function can be expressed as a polynomial through a Taylor Series expansion:

$$f(x) = f(a) + \frac{(x-a)}{1!}\frac{df(x)}{dx}\bigg|_{x=a} + \frac{(x-a)^2}{2!}\frac{d^2 f(x)}{dx^2}\bigg|_{x=a} + \cdots$$

where $a$ is a point about which the function is expanded. Note that if $a$ represents a quiescent point for a voltage, then the reciprocal of the coefficient first linear represents the small signal impedance.

# SPICE Example

The amplifier circuit can be constructed in B2SPICE using the BJT npn (Q) part from the menu. The “edit simulation model” option can then be used to set the “ideal forward beta”

The input can be set to a sinusoid at desired frequency and amplitude for a transient analysis.

SPICE can also do a Fourier analysis to observed effects of clipping and distortion. There should be no harmonic energy for perfect amplification.

# SPICE Example

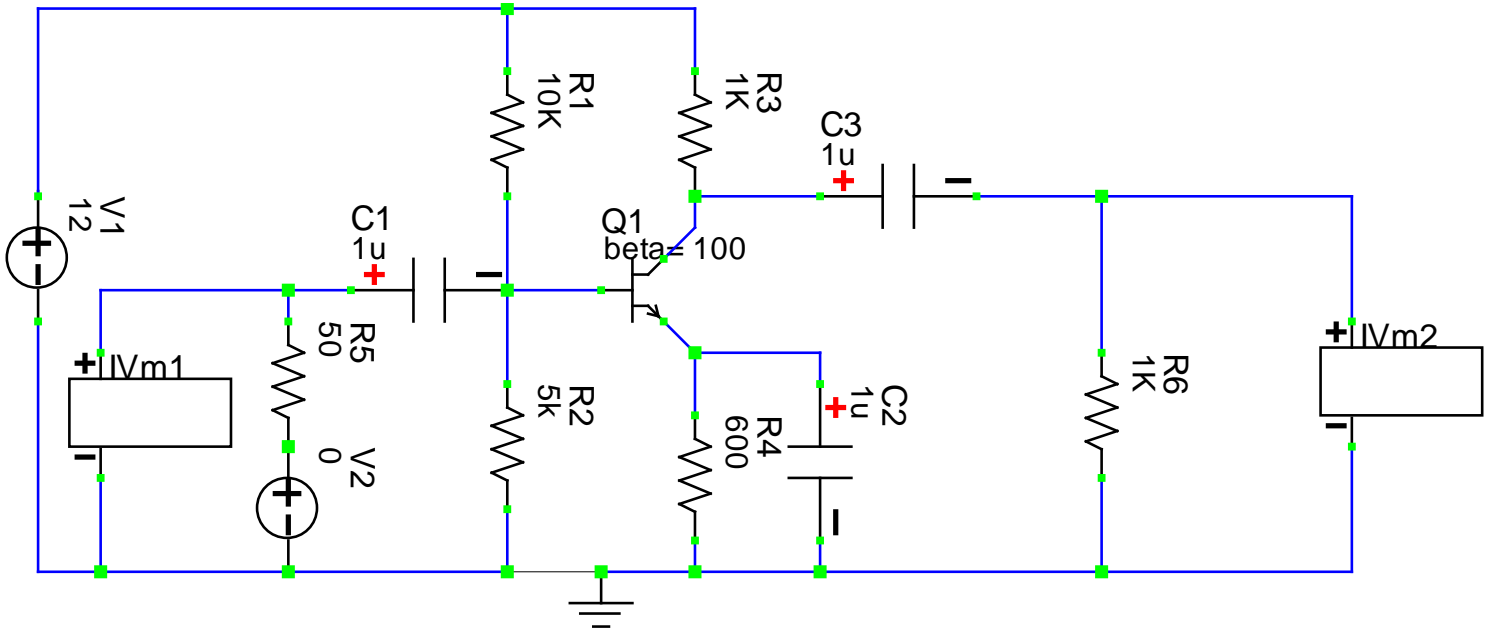

Example circuit with meters to monitor input and output:

# SPICE Example

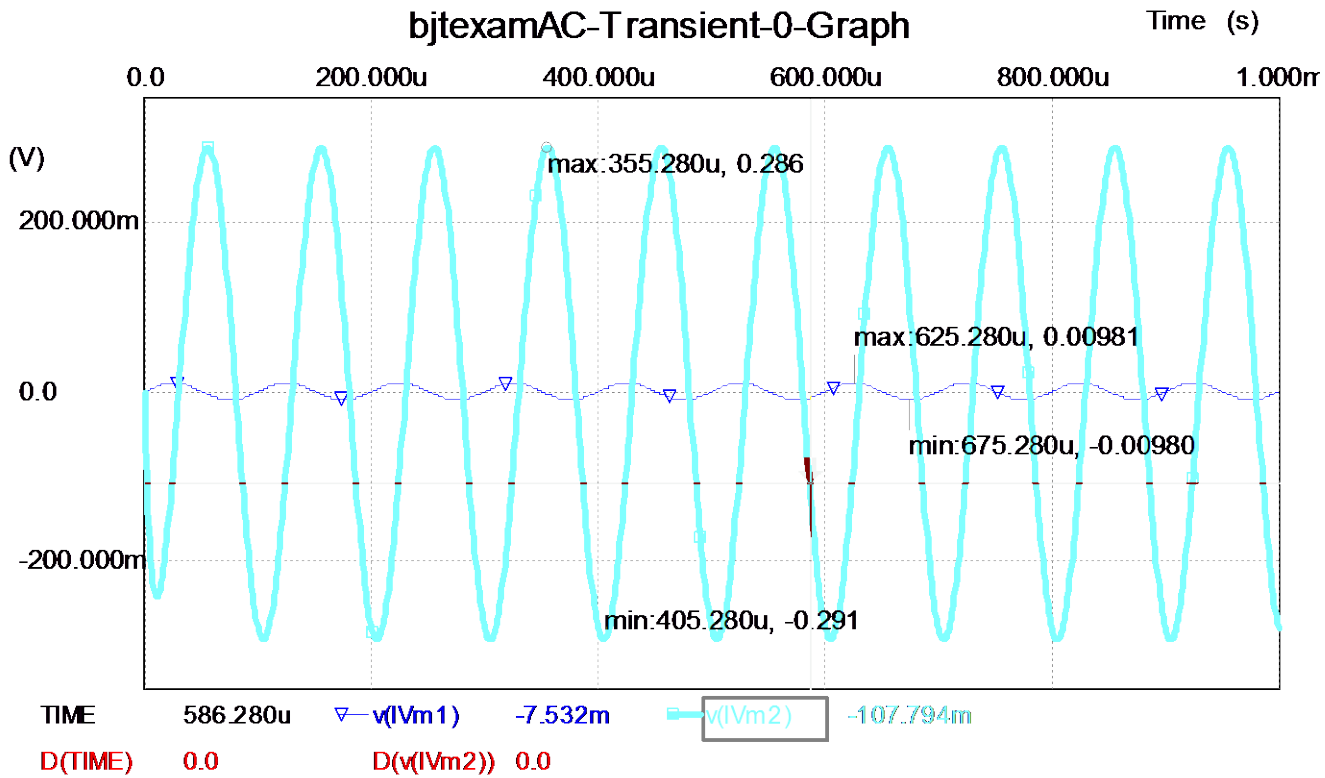

Graphic output for .03 V sine wave input (IVM1) at 10 kHz. Output is shown for meter IVM2.

**What would the gain of this amplifier be at 10 kHz?**

# SPICE Example

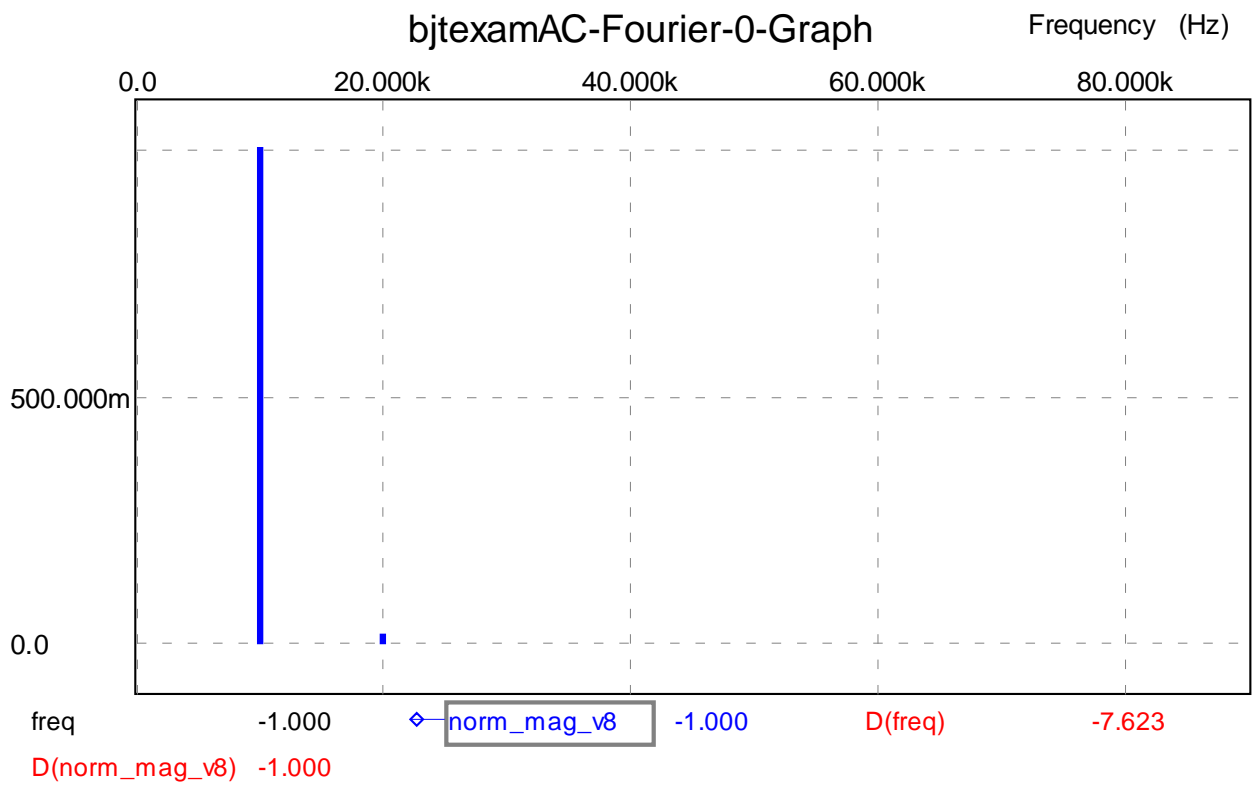

Fourier analysis of output. Frequency magnitude plot for output at meter IVM2.

# SPICE Example

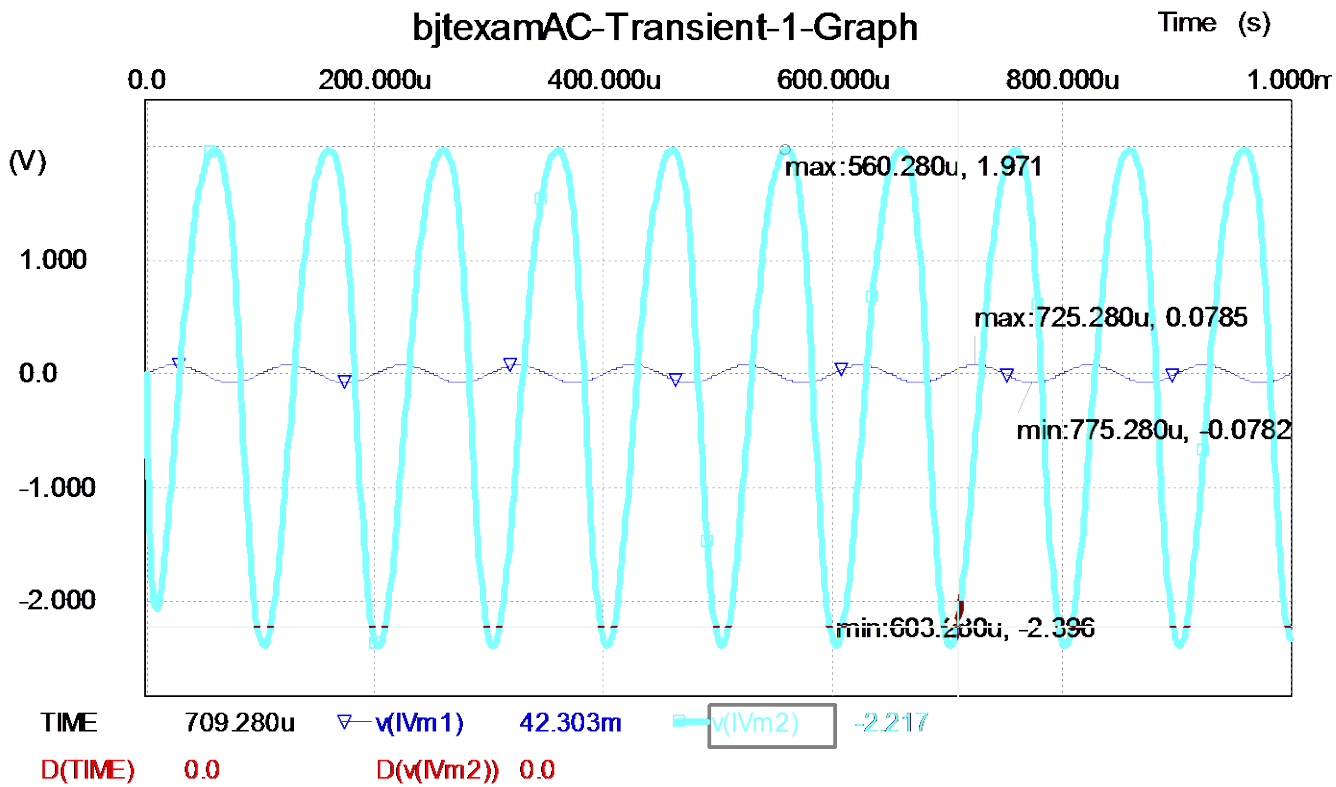

Graphic output for .08 V sine wave input (IVM1) at 10 kHz. Output is show for meter IVM2.

**What would the gain of this amplifier be at 10 kHz?**

# SPICE Example

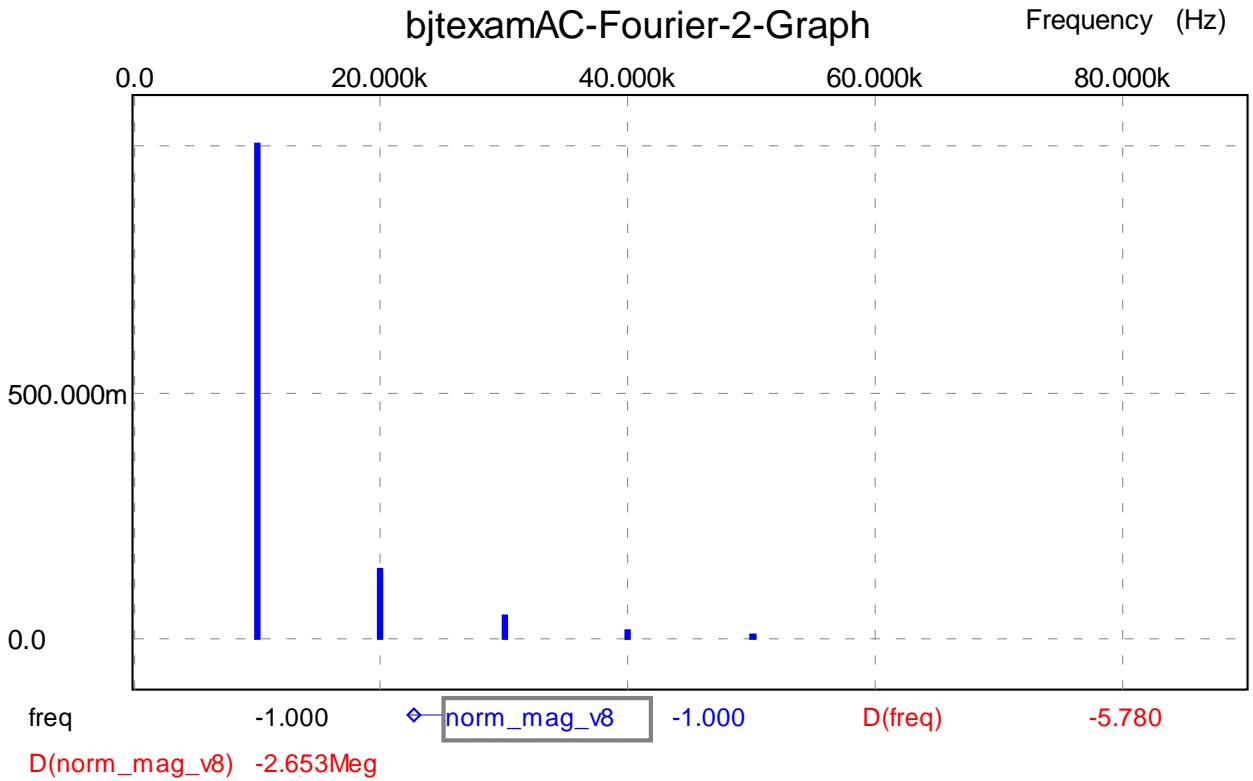

Fourier analysis of output. Frequency magnitude plot for output at meter IVM2.

# SPICE Example

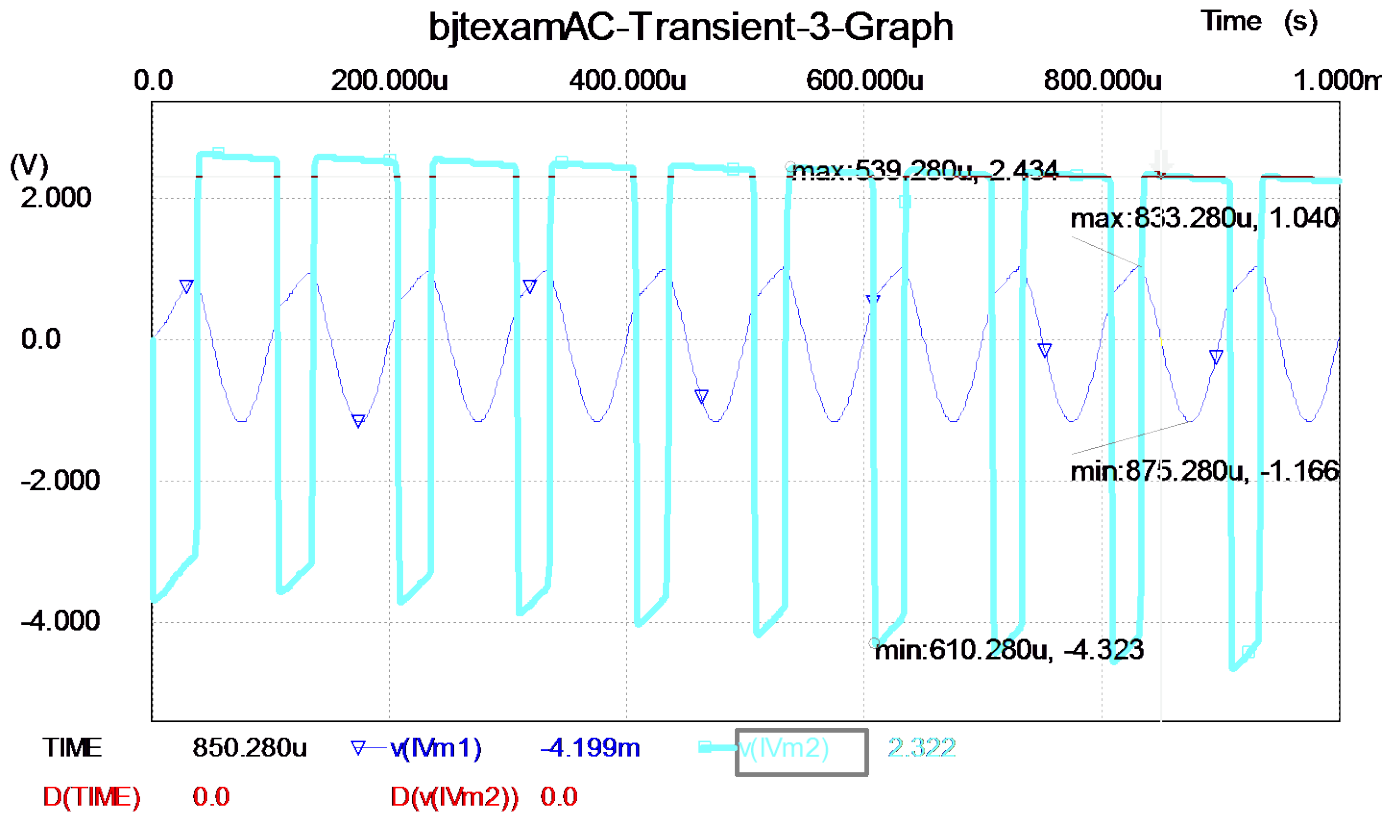

Graphic output for 1.2 V sine wave input (IVM1) at 10 kHz. Output is show for meter IVM2.

**What would the gain of this amplifier be at 10 kHz?**

# SPICE Example

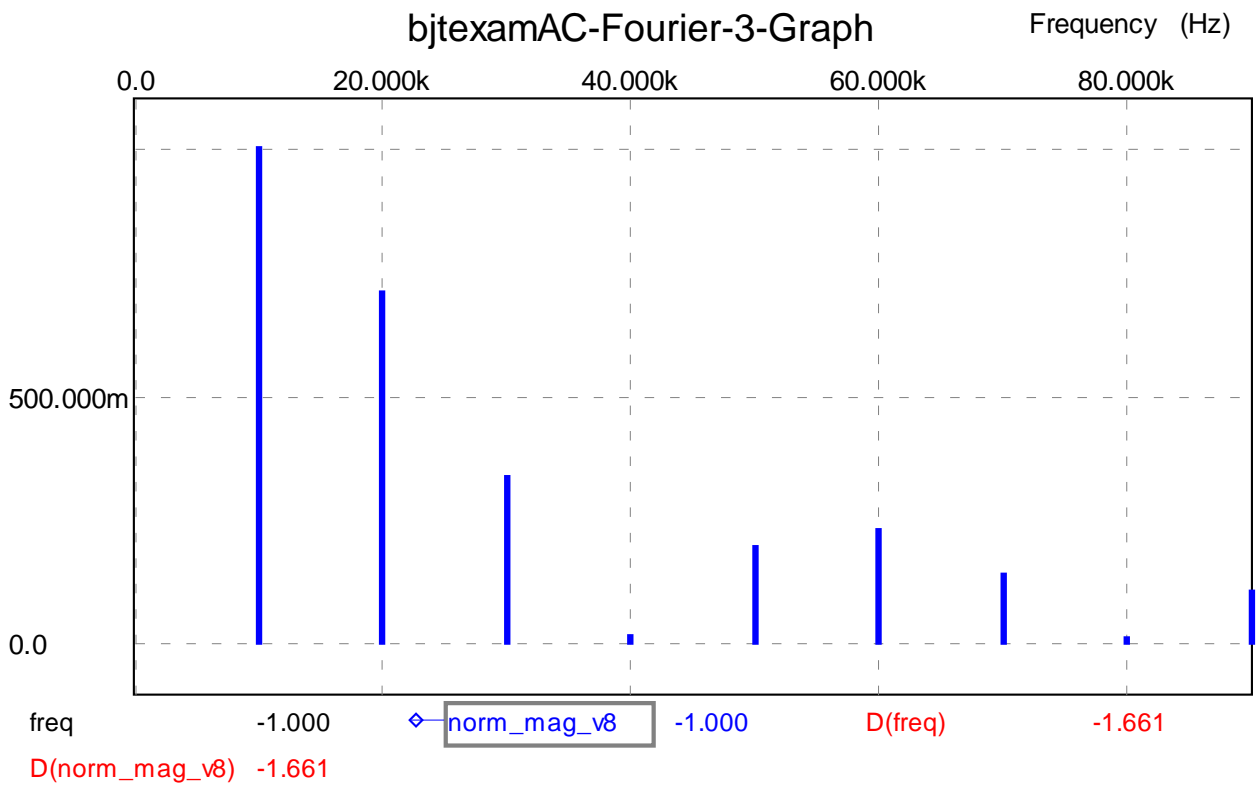

Fourier analysis of output. Frequency magnitude plot for output at meter IVM2.

# BJT Circuit Parameters

How can $\beta$ be found experimentally?

How can voltage gain be determined experimentally?

How can the input and output resistances be determined experimentally?